FOLENS

First steps to Telling the Time 2

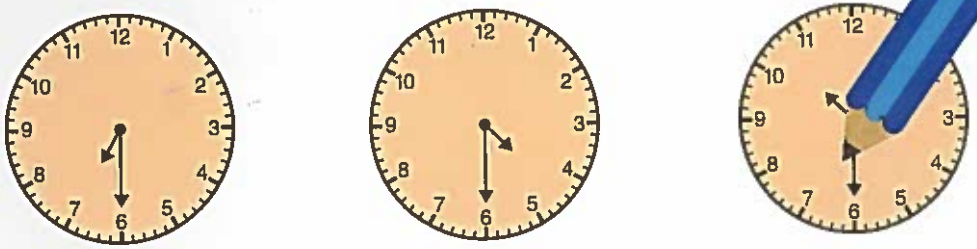

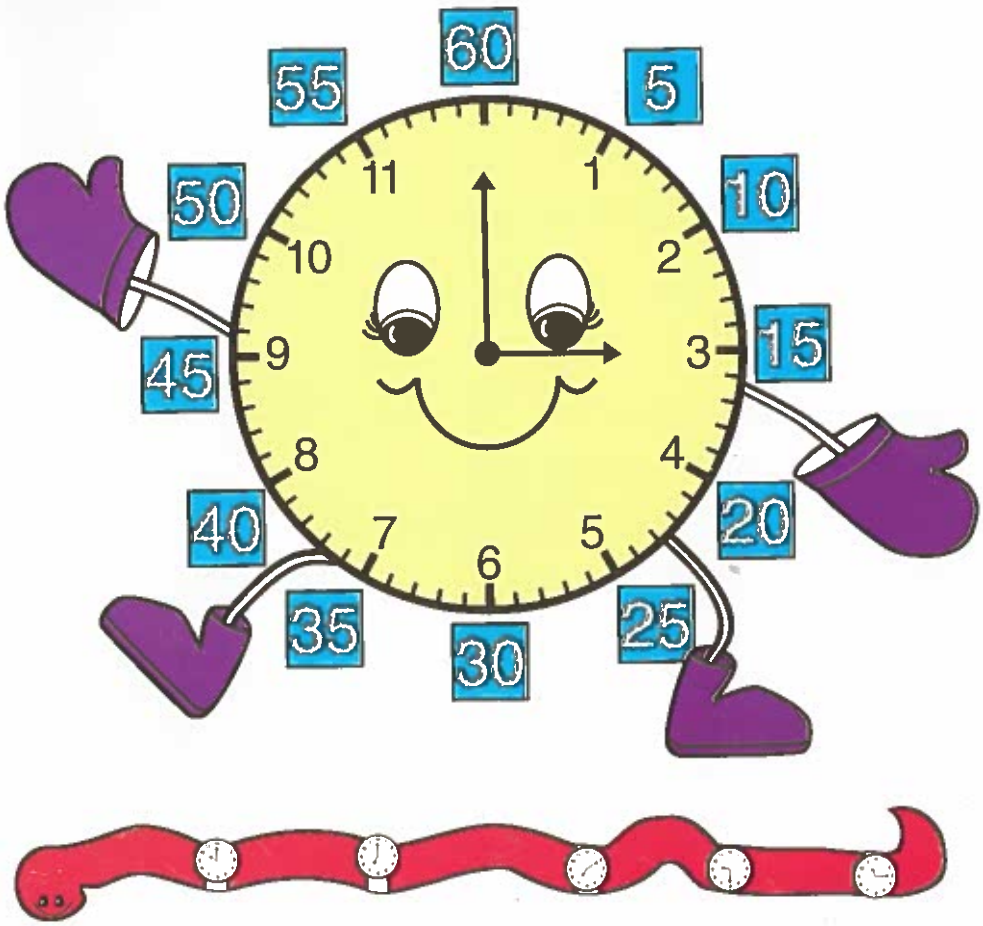

COPIABLE

F8614

Note: Run on tag. Put hands on with brass paper fasteners.

1.

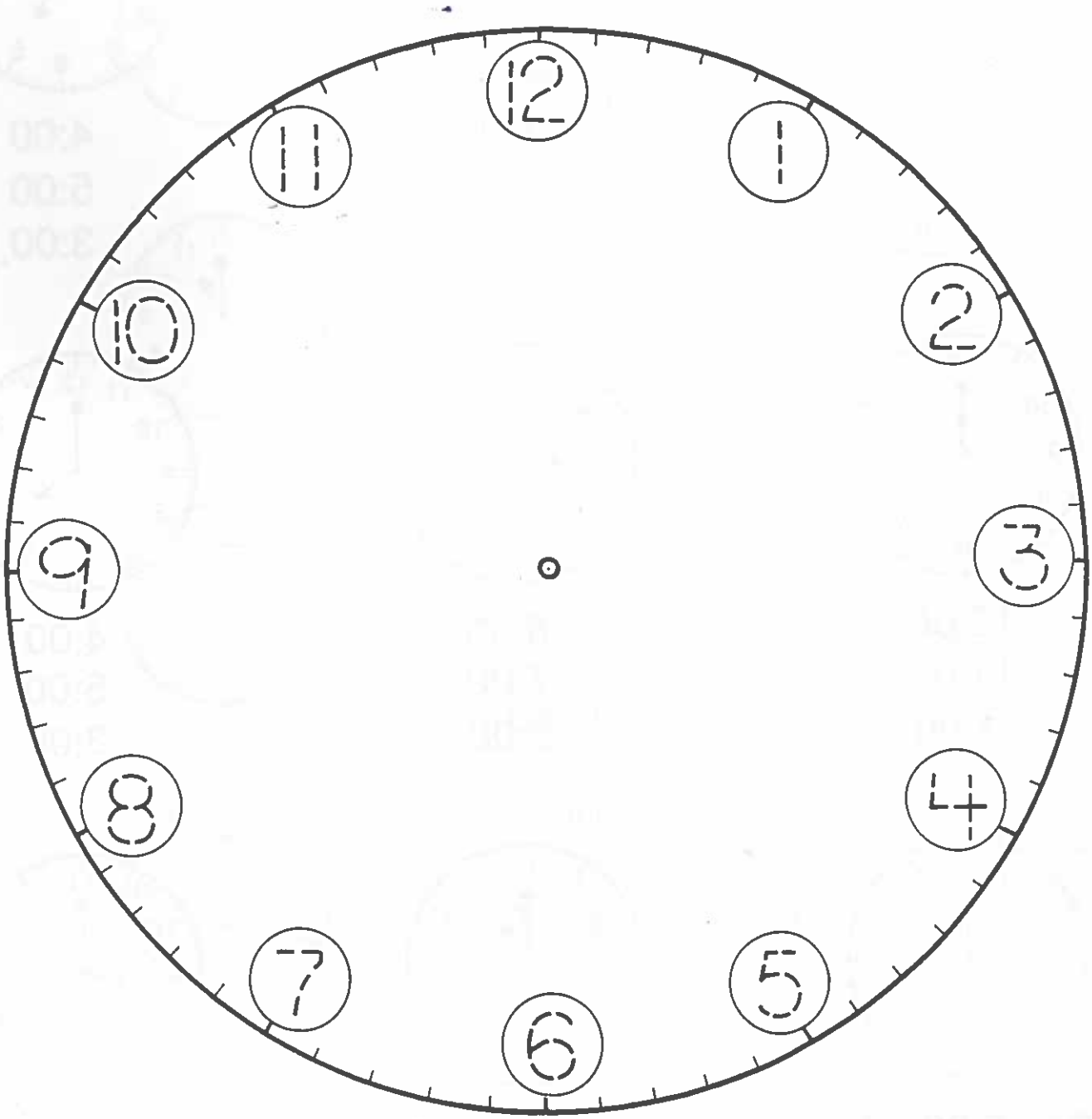

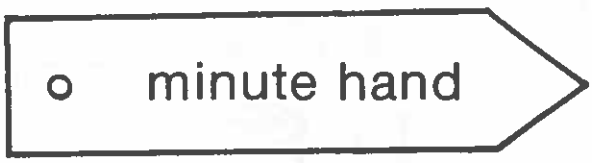

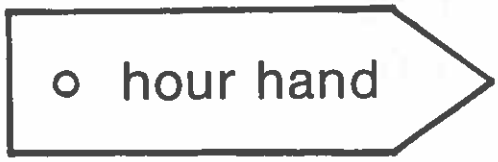

Write numbers 2. Cut out 3. Put on hands

Circle the time:

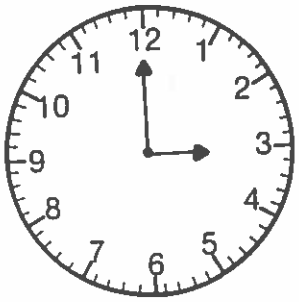

2:00
4:00
3:00

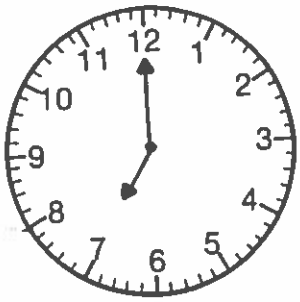

7:00
11:00
6:00

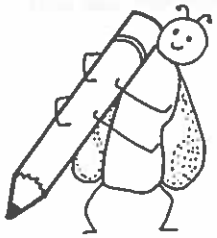

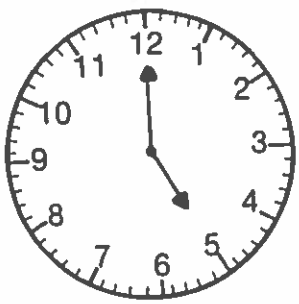

4:00
5:00
3:00

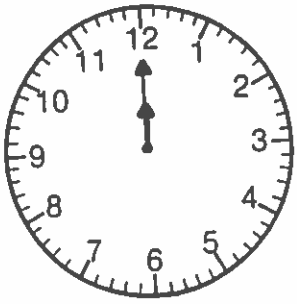

12:00
11:00
1:00

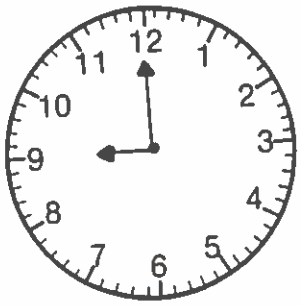

8:00
7:00
9:00

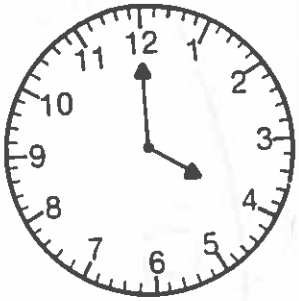

4:00
5:00
3:00

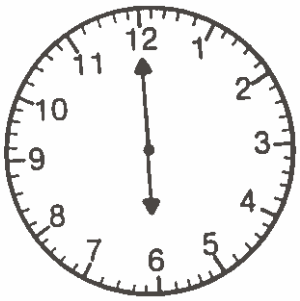

5:00
6:00
7:00

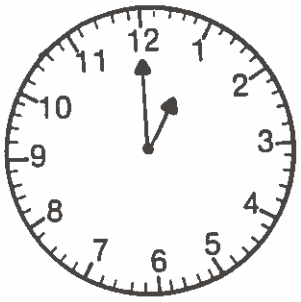

11:00
12:00
1:00

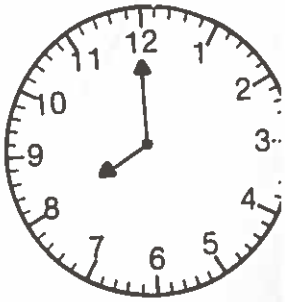

8:00
9:00
7:00

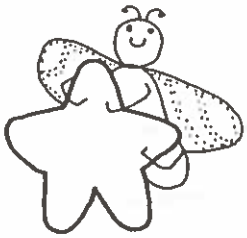

©F

Match:

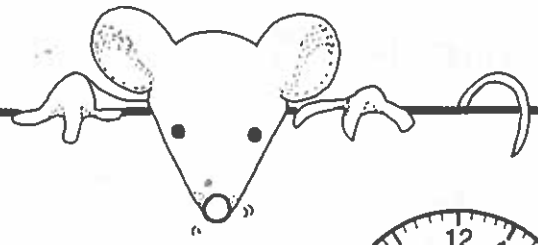

1. 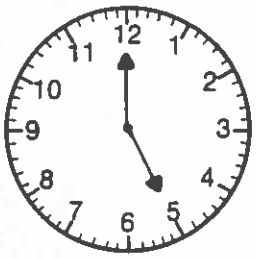

2. 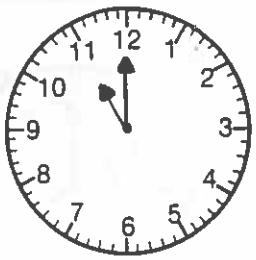

3. 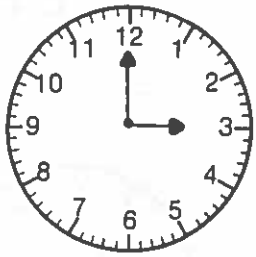

4. 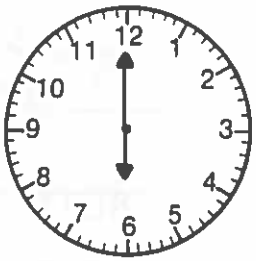

5. 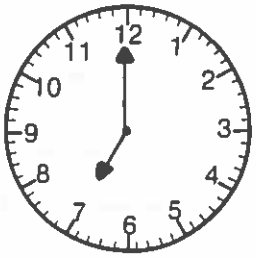

3:00

5:00

9:00

1:00

11:00

4:00

6:00

12:00

7:00

2:00

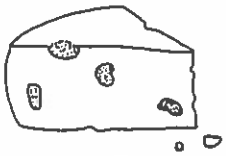

6. 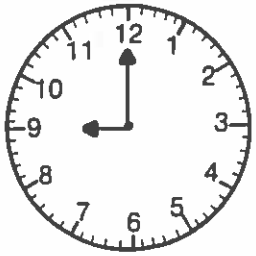

7. 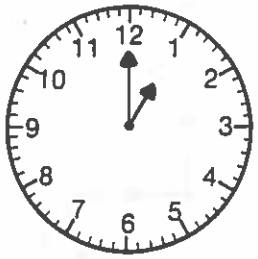

8. 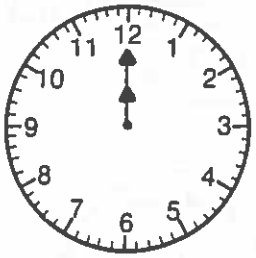

9. 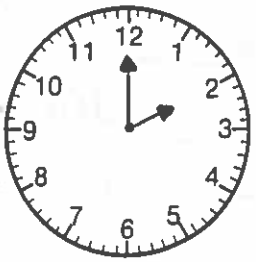

10. 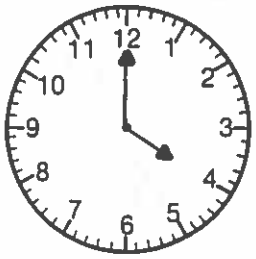

What time is it?

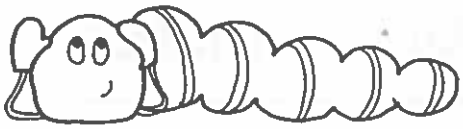

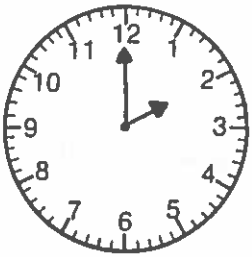

2 o'clock

2:00

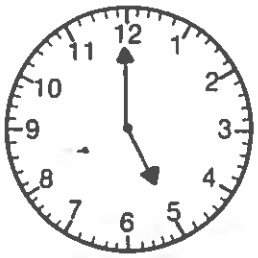

____ o'clock

____ : ____

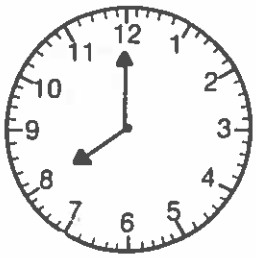

____ o'clock

____ : ____

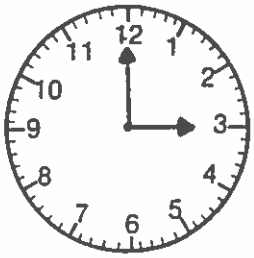

____ o'clock

____ : ____

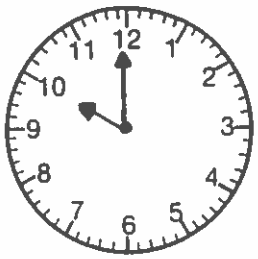

____ o'clock

____ : ____

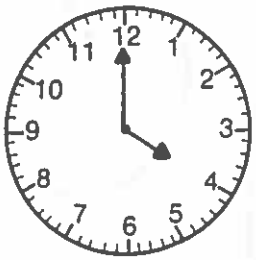

____ o'clock

____ : ____

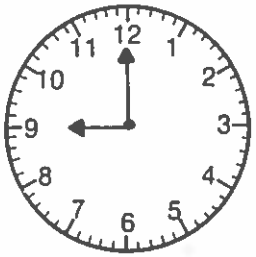

____ o'clock

____ : ____

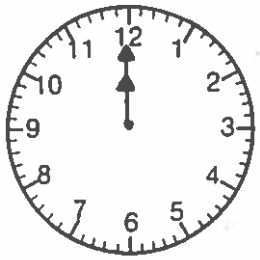

____ o'clock

____ : ____

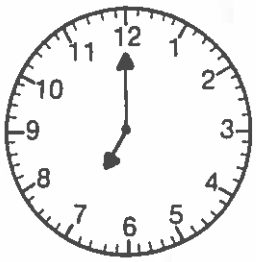

____ o'clock

____ : ____

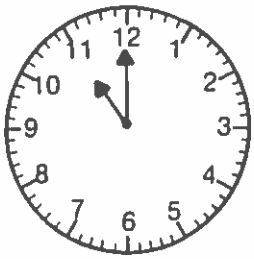

____ o'clock

____ : ____

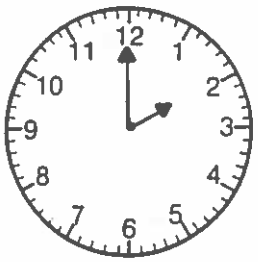

____ o'clock

____ : ____

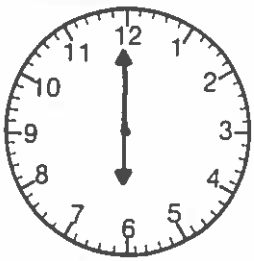

____ o'clock

____ : ____

© Folens

Put the hands on the clocks:

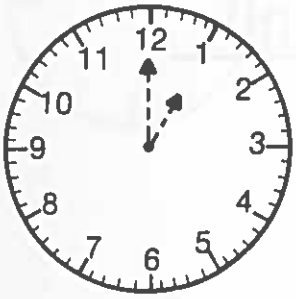

1:00

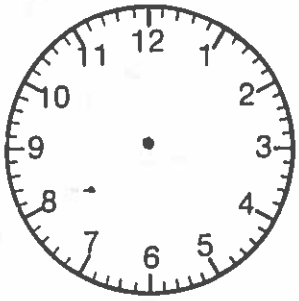

6:00

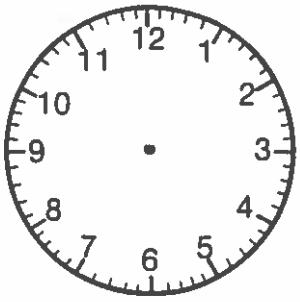

4:00

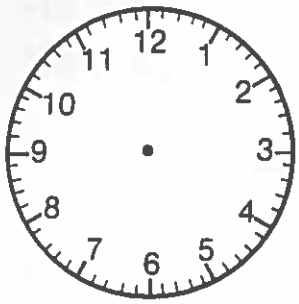

11:00

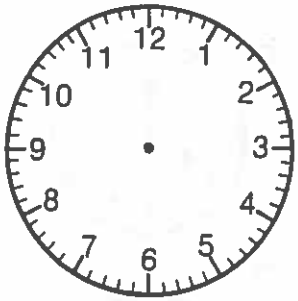

8:00

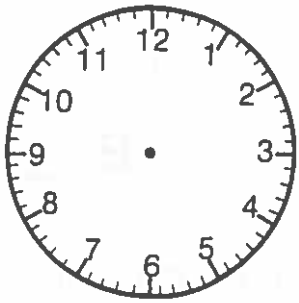

2:00

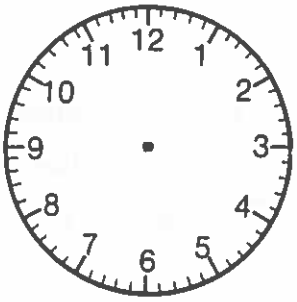

7 o'clock

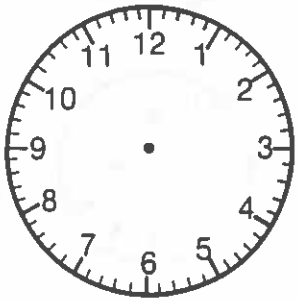

12 o'clock

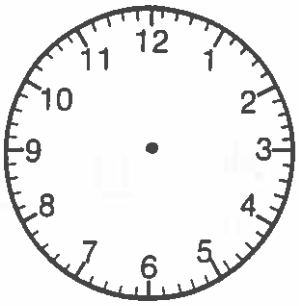

9 o'clock

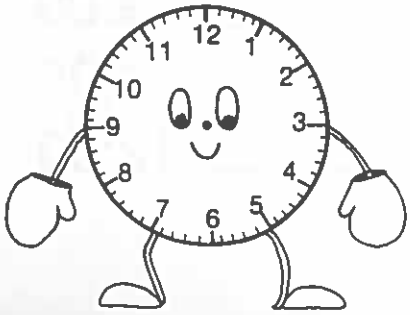

© Folens

1 hour before		1 hour later
4:00	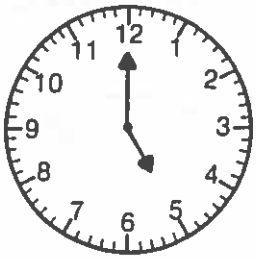	6:00

A. _____ : _____ 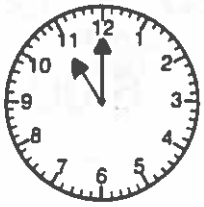 _____ : _____

B. _____ : _____ 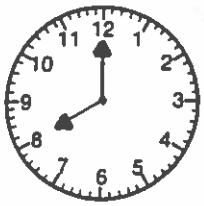 _____ : _____

C. _____ : _____ 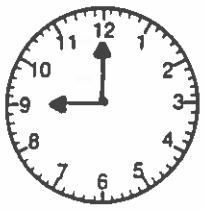 _____ : _____

D. _____ : _____ 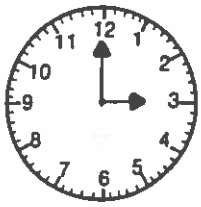 _____ : _____

E. _____	5:00	_____	I. _____	4:00	_____
F. _____	10:00	_____	J. _____	9:00	_____
G. _____	2:00	_____	K. _____	7:00	_____
H. _____	1:00	_____	L. _____	12:00	_____

© Folens

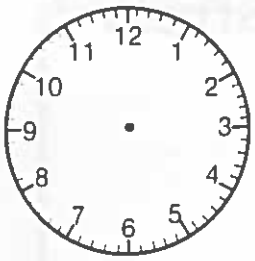

Fun at the park

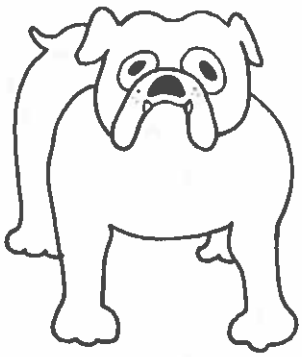

1. Ted went to the park at 2:00. He went home at 3:00. He played for _____ hour.

2. Joan went to the park at 2:00. She can stay for 3 hours. She must go home at _____ o' clock.

3. Otto played for 2 hours. He came at 10:00. He went home at _____ o'clock.

4. Ella went to the park at 1:00. She left at 3:00. She played for _____ hours.

5. Manuel can stay for 3 hours. He came at 9:00. He must go home at ___:___.

6. Rei went to the park at 3:00. He left at 5:00. He played for _____ hours.

7. Marilyn played in the park for 2 hours. She went home at 5:00. When she did she get to the park? ___:___

8. Rachel left home at 8:00. It took 1 hour to get to the park. What time did she get to the park? ___:___

What time do these clocks show?

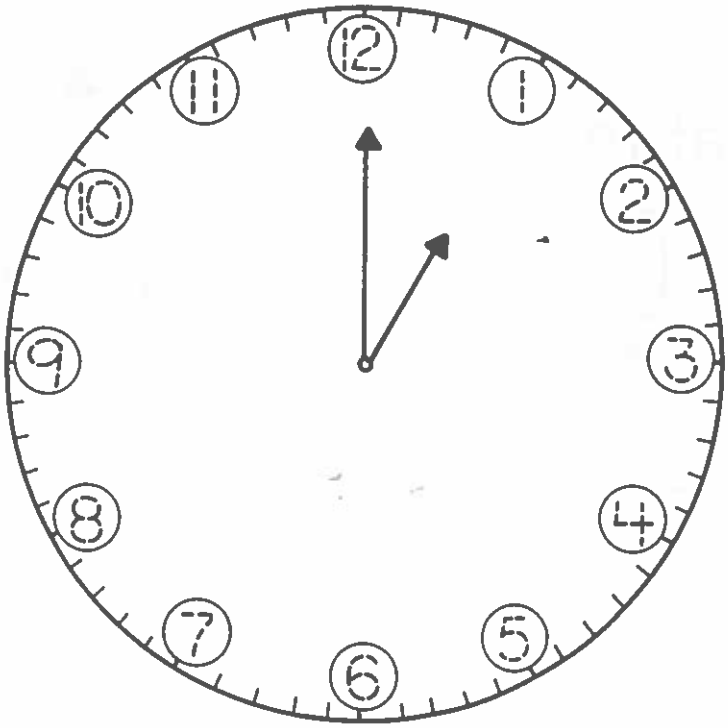

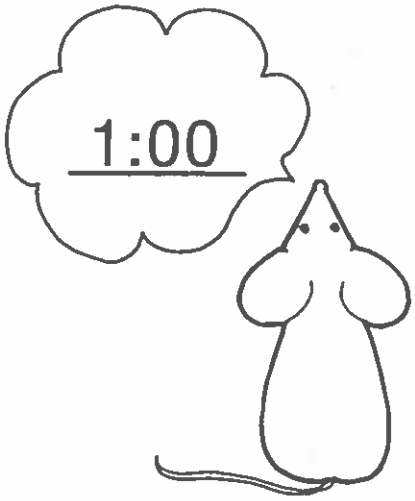

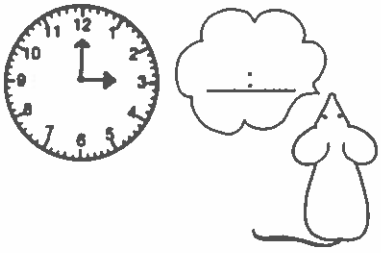

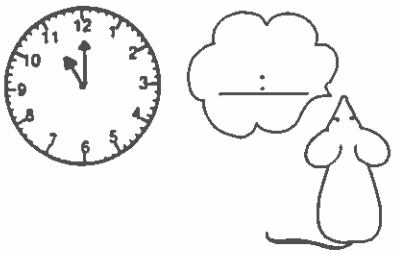

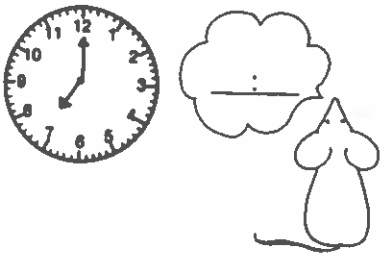

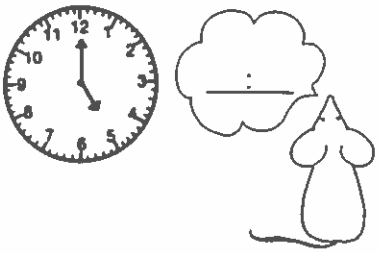

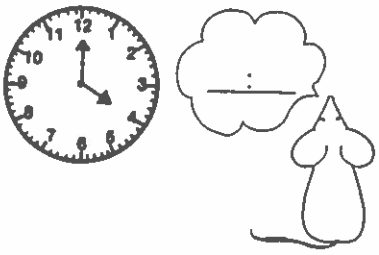

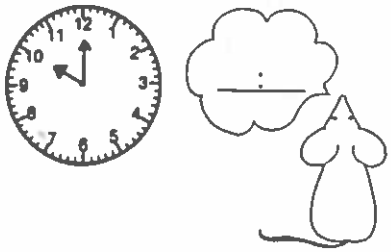

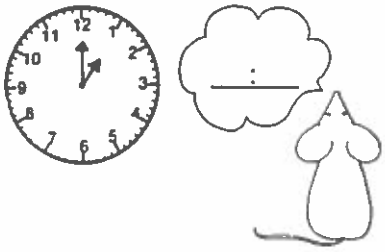

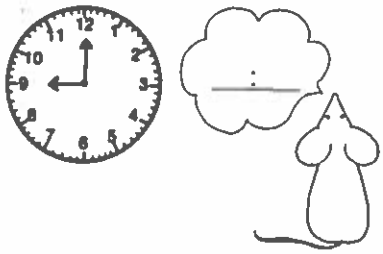

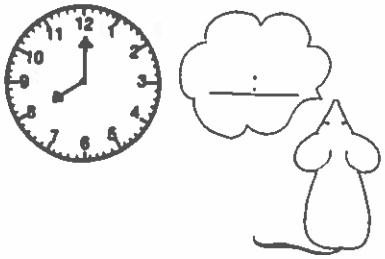

© Folens

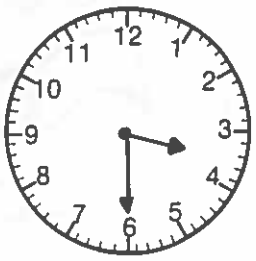

3:30
half past 3

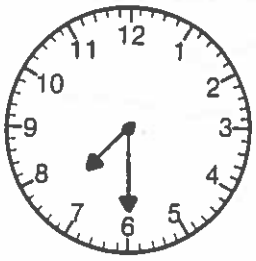

7:30
half past 7

Match:

1. 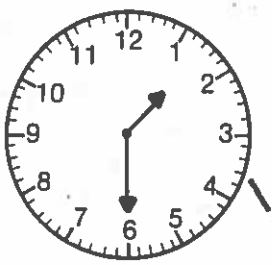

2. 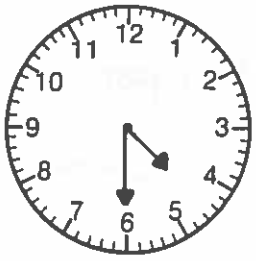

3. 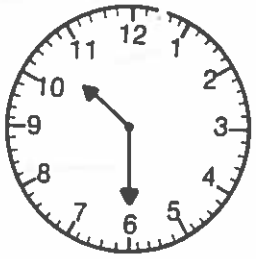

4. 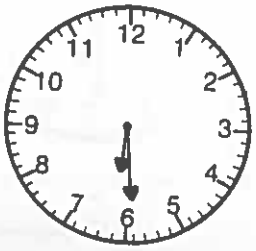

4:30

2:30

5:30

1:30

6:30

11:30

9:30

10:30

5. 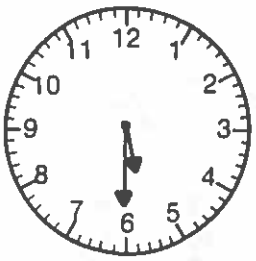

6. 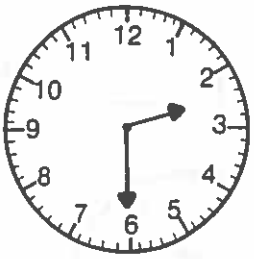

7. 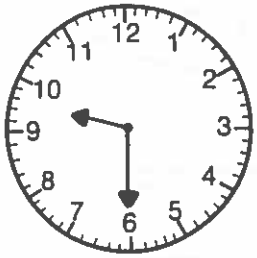

8. 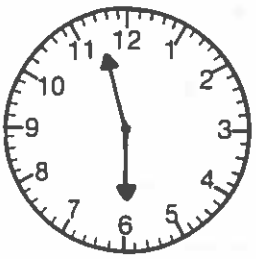

What time is it?

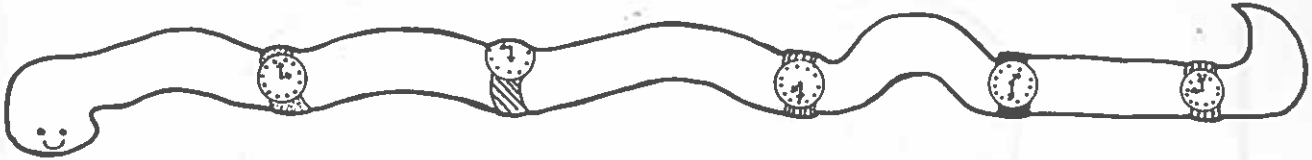

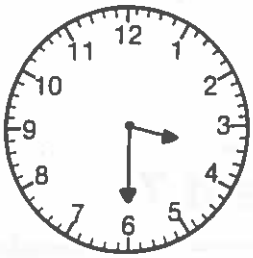

3:30

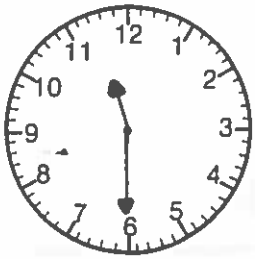

____ : ____

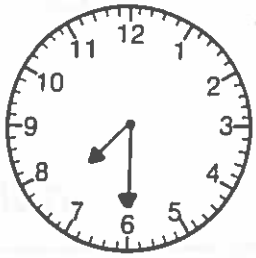

____ : ____

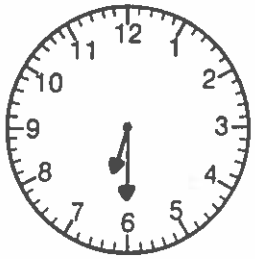

half past ____

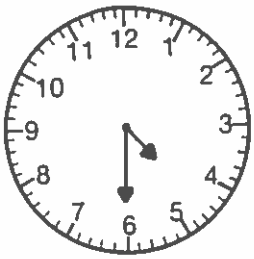

half past ____

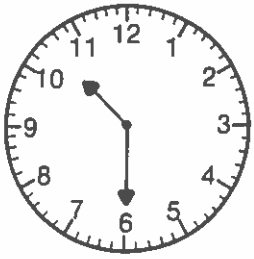

half past ____

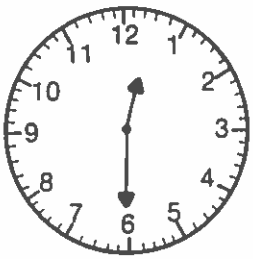

____ : ____

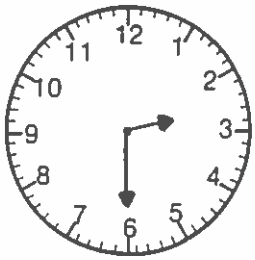

____ : ____

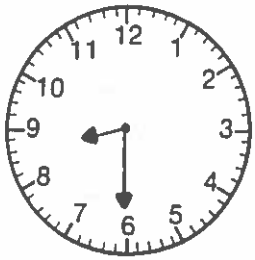

____ : ____

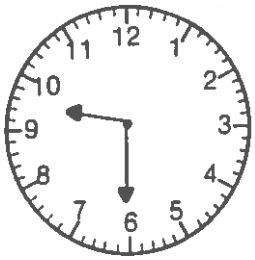

____ : ____

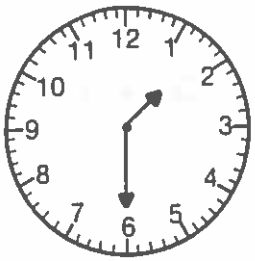

____ : ____

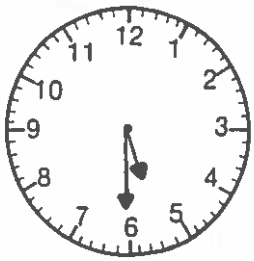

____ : ____

© Folens

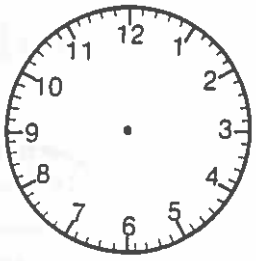

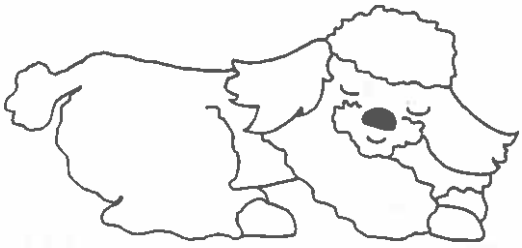

One hour later:

4:30	5:30	7:30	_____
9:30	_____	1:30	_____
6:30	_____	11:30	_____
5:30	_____	2:30	_____
8:30	_____	12:30	_____

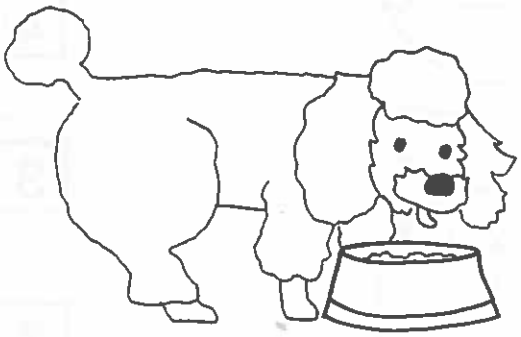

One hour before:

5:30	6:30	_____	11:30
_____	4:30	_____	2:30
_____	9:30	_____	10:30
_____	3:30	_____	8:30
_____	5:30	_____	7:30

© Folens

Match:

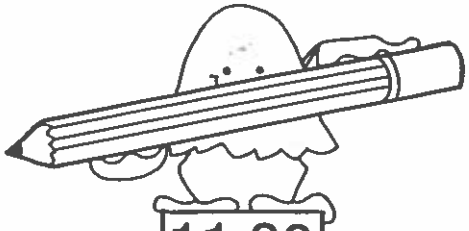

1. 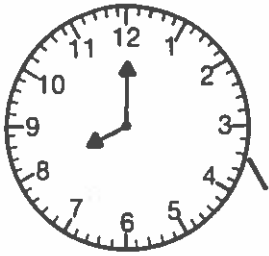

2. 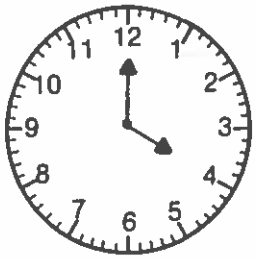

3. 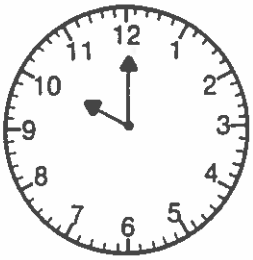

4. 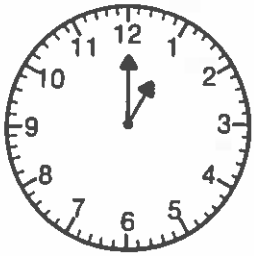

5. 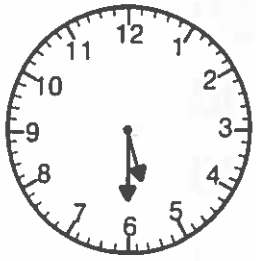

11:30

10:00

2:30

6:00

8:00

4:00

3:30

7:30

1:00

5:30

6. 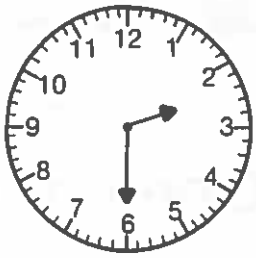

7. 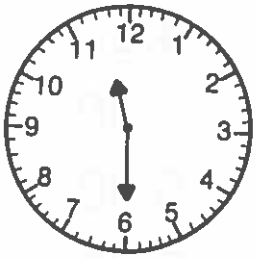

8. 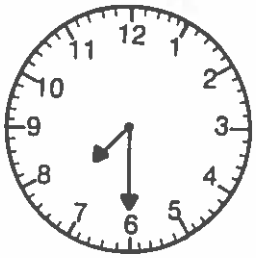

9. 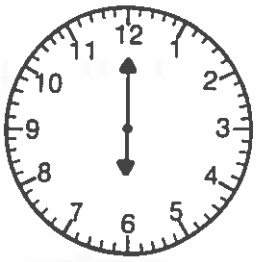

10. 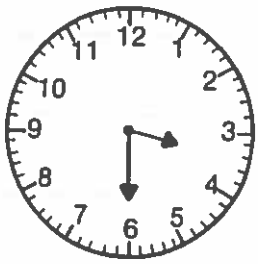

© Folens

What time is it?

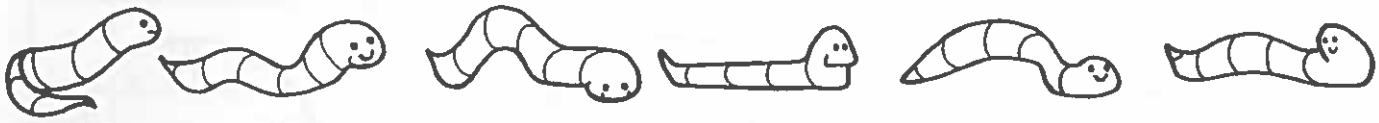

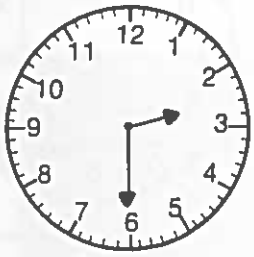

2:30

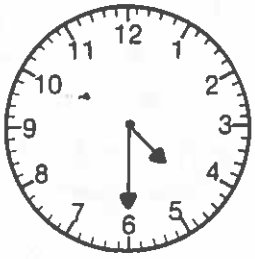

4:30

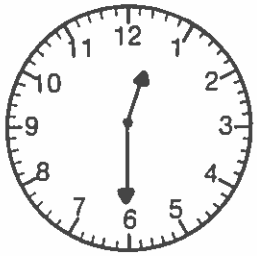

:

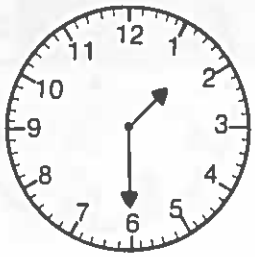

:

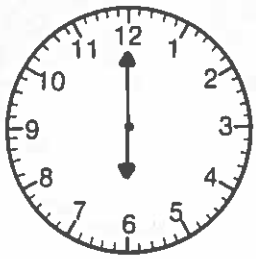

:

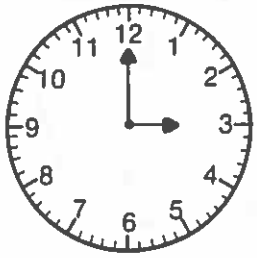

:

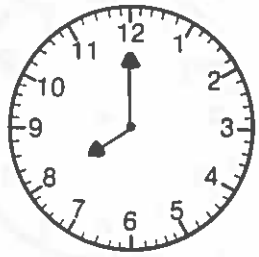

:

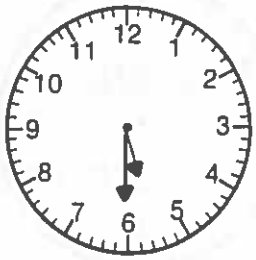

:

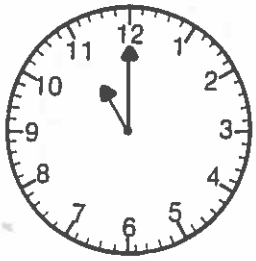

:

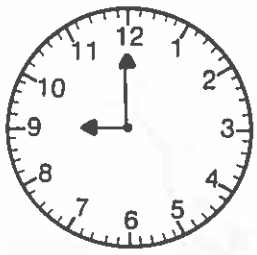

:

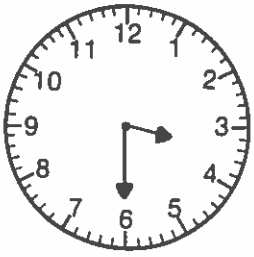

:

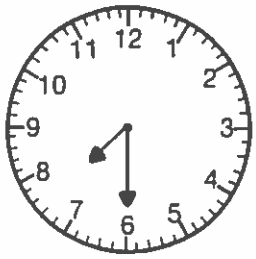

:

© Folens

Put hands on the clocks:

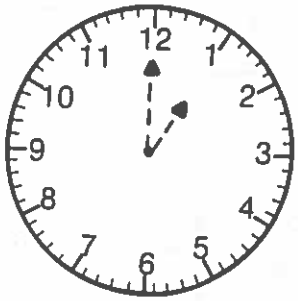

1:00

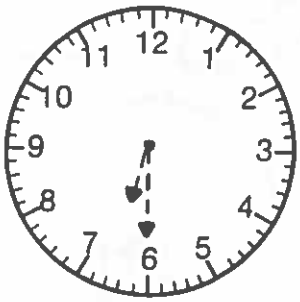

6:30

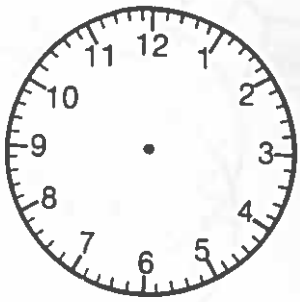

4:00

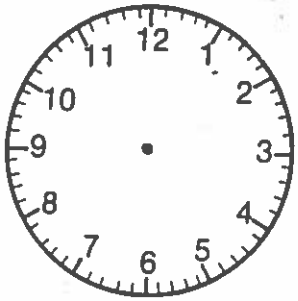

12:00

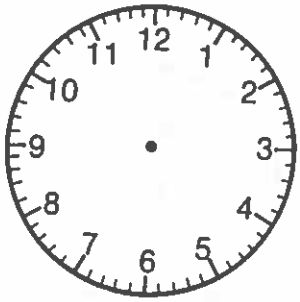

2:30

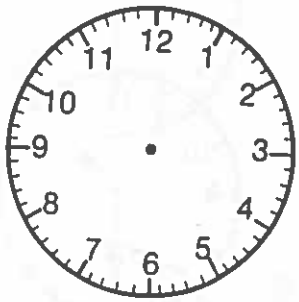

10:00

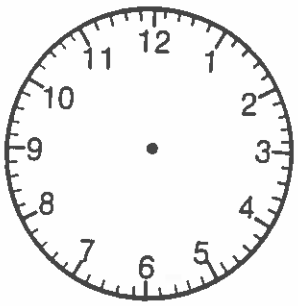

7:00

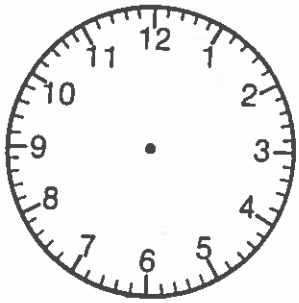

8:30

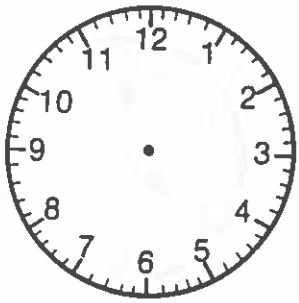

5:00

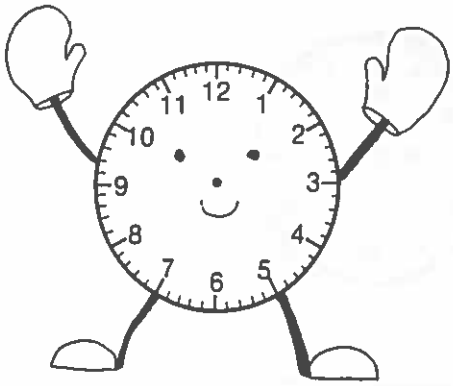

© Folens

Dinner Time

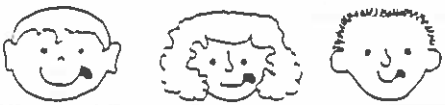

7					
6					
5					
4					
3					
2					
1					

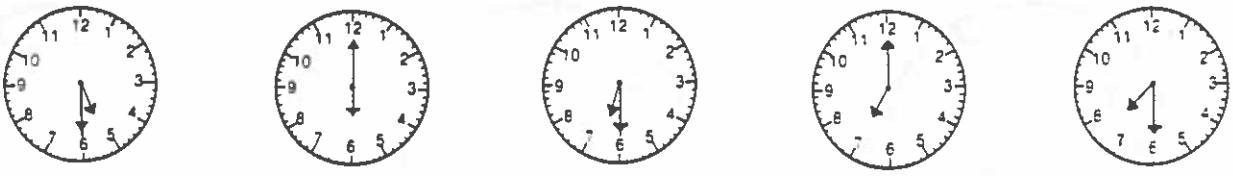

1. How many ate at 7:00? _____

2. How many ate at 5:30? _____

3. How many ate at 6:00? _____

4. How many ate at 6:30? _____

5. How many ate at 7:30? _____

6.

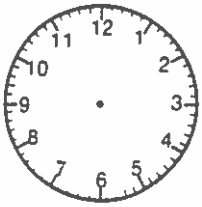

Ask three friends:

_____	___:___
name	time
_____	___:___
_____	___:___

7. Show the time you eat dinner.

© Folens

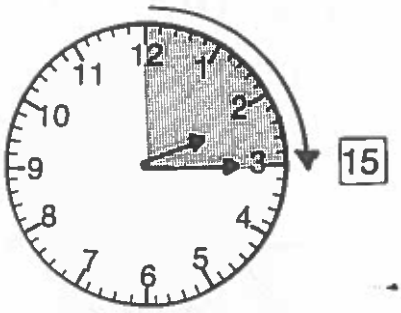

2:15

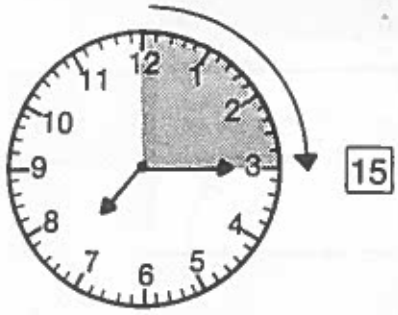

7:15

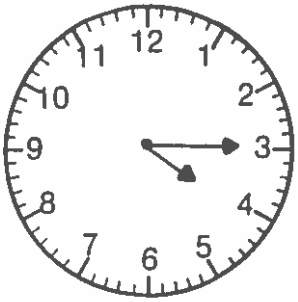

4:15

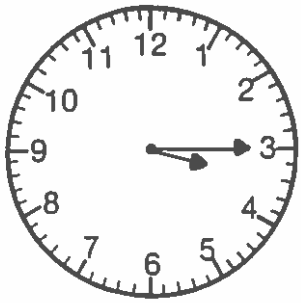

:15

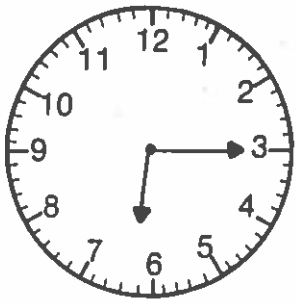

:15

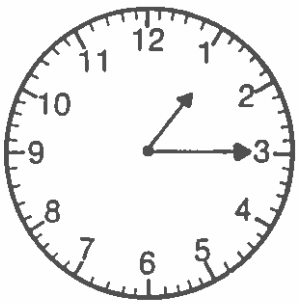

:

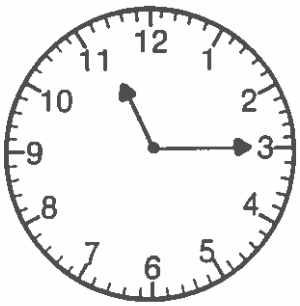

:

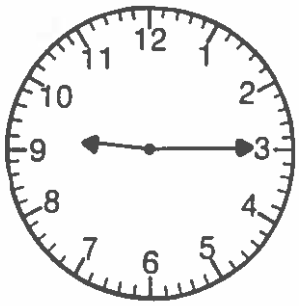

:

 © Folens

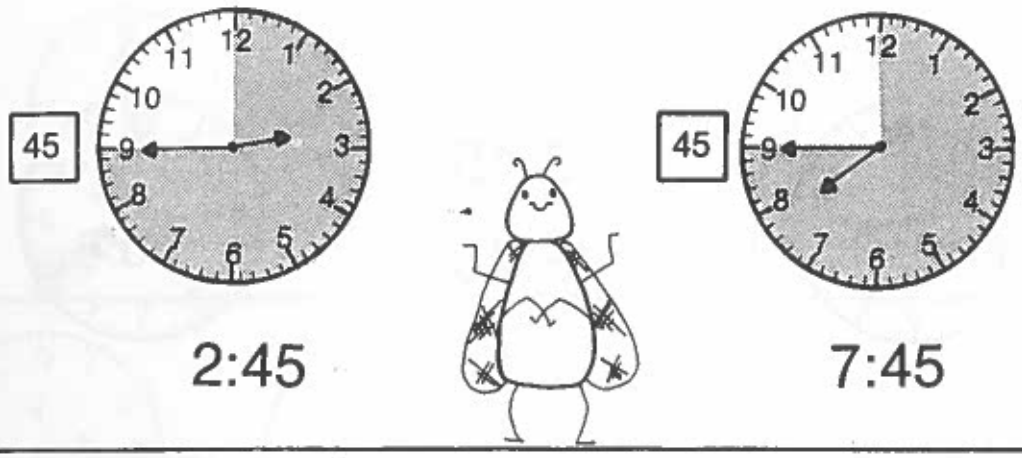

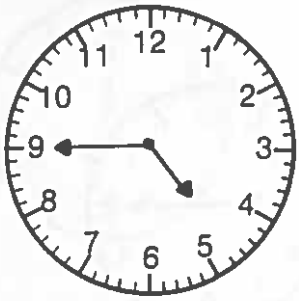

4:45

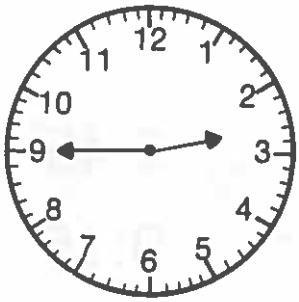

:45

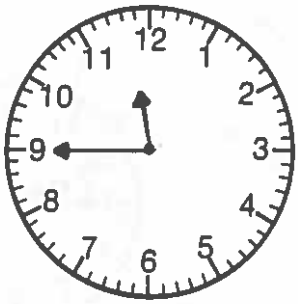

:45

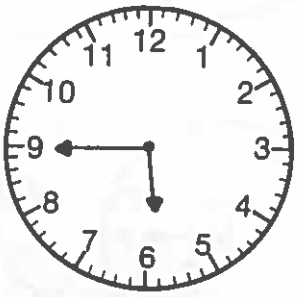

:

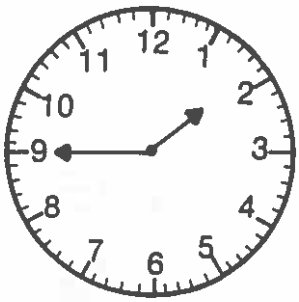

:

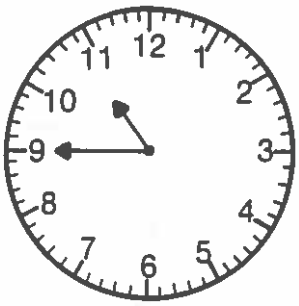

:

© Folens